Nombre _____ Fecha _____

1

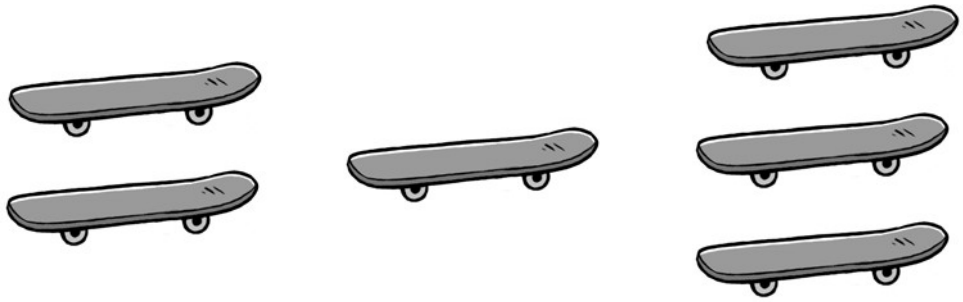

Cuenta y completa las sumas.

$\square + \square + \square = \square$

$$\begin{array}{r} \square \\ \square \\ + \ \square \\ \hline \square \end{array}$$

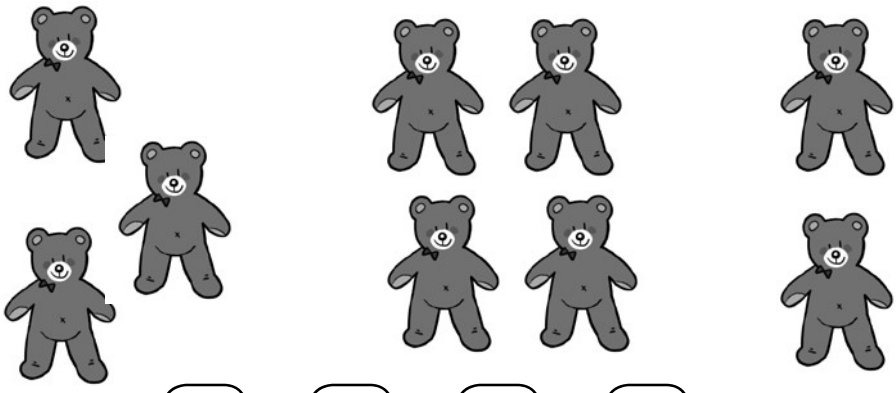

$\square + \square + \square = \square$

$$\begin{array}{r} \square \\ \square \\ + \ \square \\ \hline \square \end{array}$$

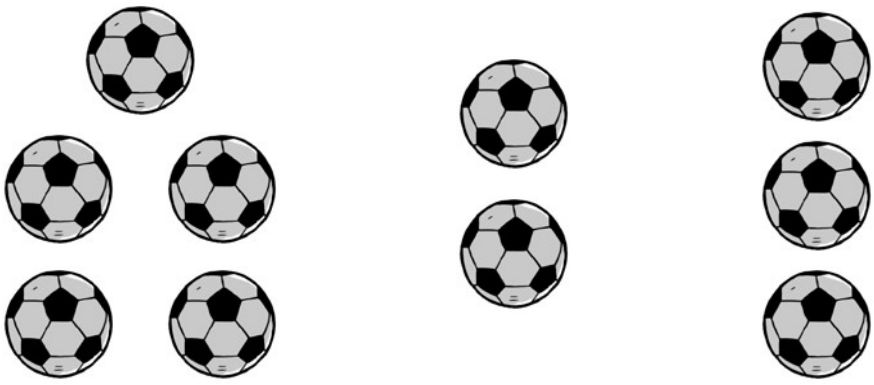

$\square + \square + \square = \square$

$$\begin{array}{r} \square \\ \square \\ + \ \square \\ \hline \square \end{array}$$